PONOVITEV

1. Spodnjim strukturam dopiši:

   - kemijsko formulo
   - določi skupino med katere spadajo (kisline/baze/soli).

   Če je snov kislina jo umesti med ustrezne kisline (binarne/okso/karboksilne kisline).

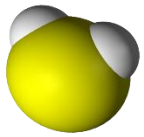	_____ _____ _____	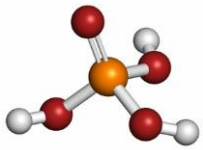	_____ _____ _____
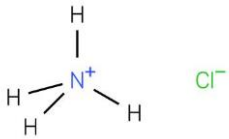	_____ _____ _____	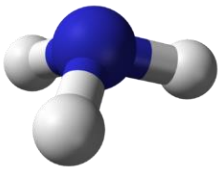	_____ _____ _____
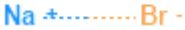	_____ _____ _____	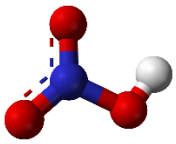	_____ _____ _____
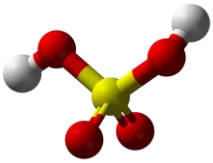	_____ _____ _____	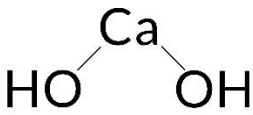	_____ _____ _____
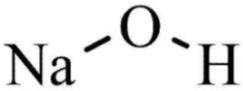	_____ _____ _____	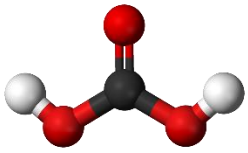	_____ _____ _____
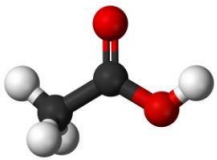	_____ _____ _____	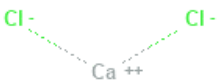	_____ _____ _____